Maths Monday

Measuring Time in Minutes

Lesson 14

In Focus

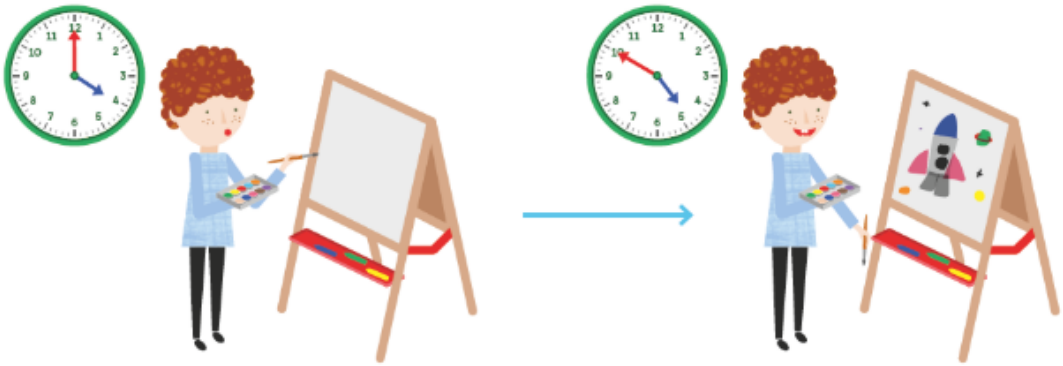

How long did Elliott take to finish the painting?

Let's Learn

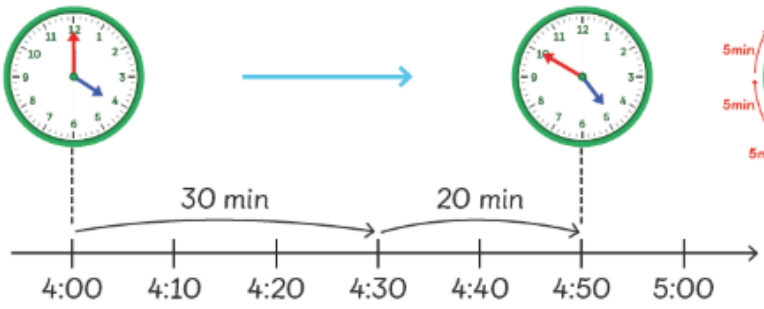

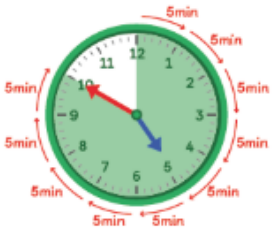

1 Find the number of minutes Elliott took to paint.

Elliott took 50 minutes to finish the painting.

2

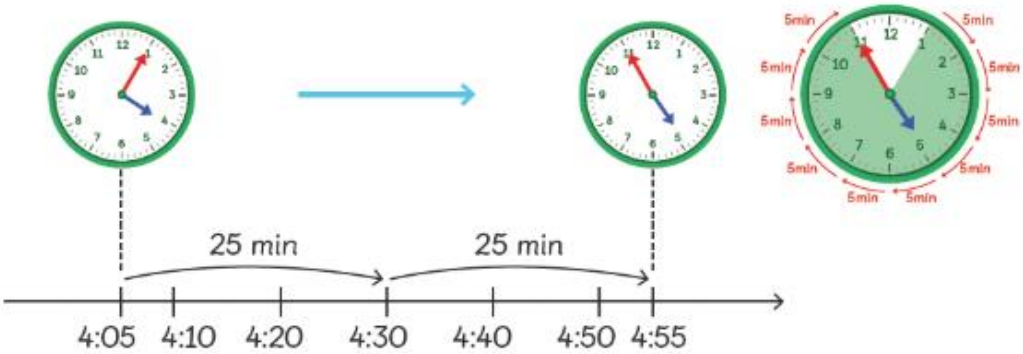

If Elliott started at 4:05 p.m., at what time would he finish the painting?

Elliott would finish the painting at 4:55 p.m.

3

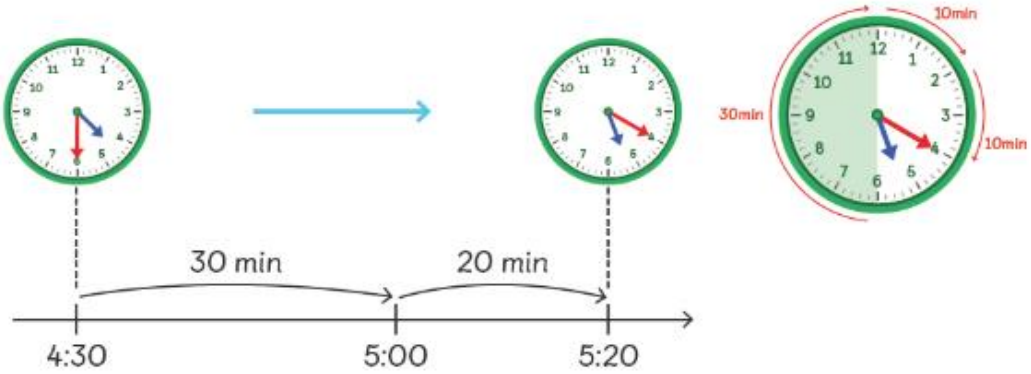

If Elliott started at 4:30 p.m., at what time would he finish the painting?

Elliott would finish the painting at 5:20 p.m.

4 Lulu wants to watch "Eastenders".
How long is the programme?

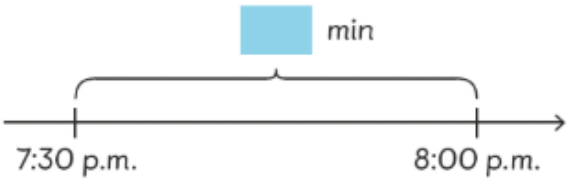

The programme lasts for ☐ minutes.

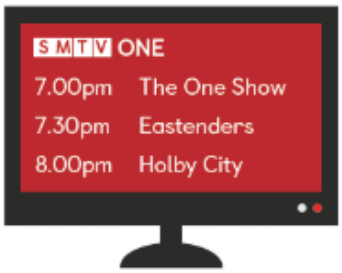

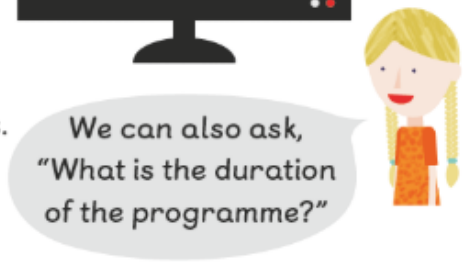

Guided Practice

1

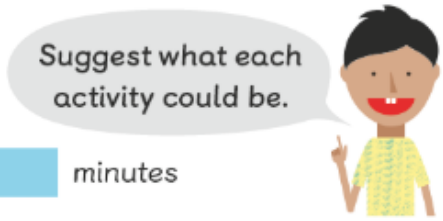

Write down how long each activity took.

start end

(a)

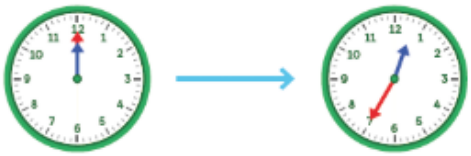

☐ minutes

(b)

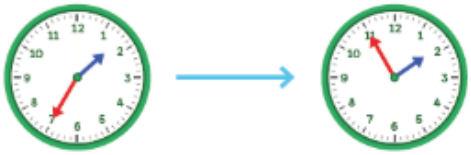

☐ minutes

(c)

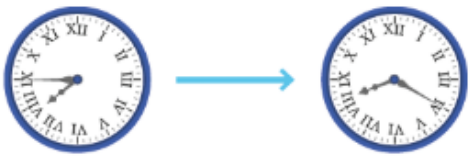

☐ minutes

2 Write down how long each activity took.

(a) start 11:06 → end 11:40

☐ minutes

(b) start 09:54 → end 10:17

☐ minutes

Complete Worksheet **14** – Page **49**

Measuring Time in Minutes

Lesson 15

In Focus

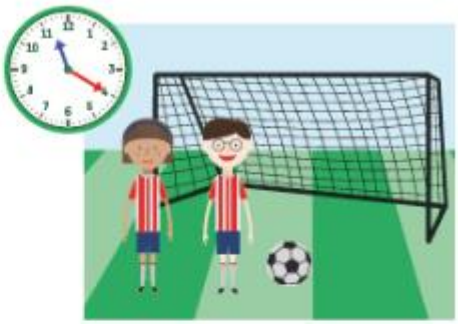

A game of football started at 11:20 a.m.
It lasted for 45 minutes.
At what time did the game end?

Let's Learn

1

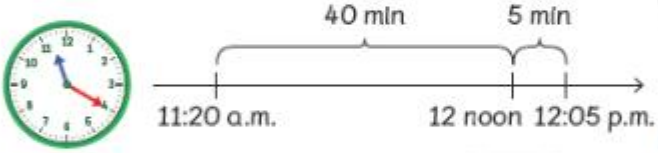

What is 45 minutes after 11:20 a.m.?

45 min
40 min 5 min

The game ended at 12:05 p.m.

In 40 minutes, it will be 12 noon.

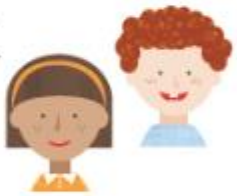

2

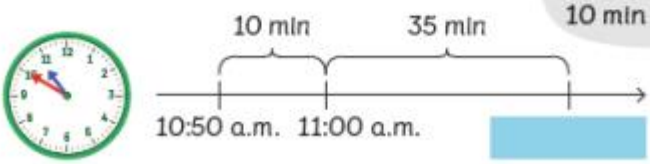

What if the game started at 10:50 a.m.?

45 min
10 min 35 min

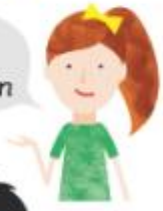

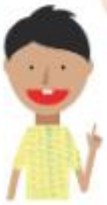

The game would end at _____.

In 10 minutes, it will be 11 a.m.

Guided Practice

1

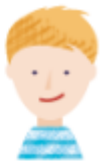

Find the time each activity ended.

Suggest an activity that takes that long.

start | end

(a) 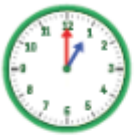 55 minutes → _____

Which activity takes the longest time?

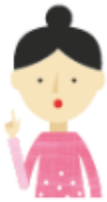

(b) 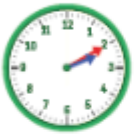 35 minutes → _____

(c) 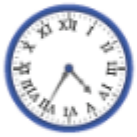 40 minutes → _____

Which activity takes the least time?

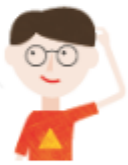

(d) 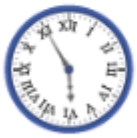 20 minutes → _____

2

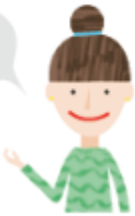

At what time did these activities end?

Which activity ends earlier?

start | end

(a) 12:07 40 minutes → _____

(b) 07:49 30 minutes → _____

Complete Worksheet **15** – Page **50**

Measuring Time in Minutes

Lesson 16

In Focus

Elliott and Lulu are meeting at the park at 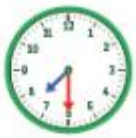 .

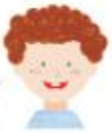

What time should they leave home?

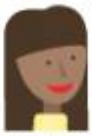

I take 25 minutes.

Elliott

I take 45 minutes.

Lulu

Let's Learn

1

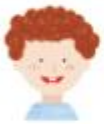

25 minutes →

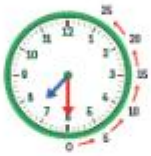

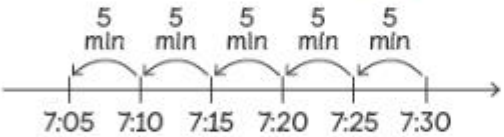

Elliott should leave at 7:05.

2

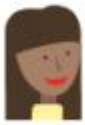

45 minutes →

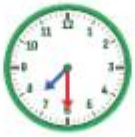

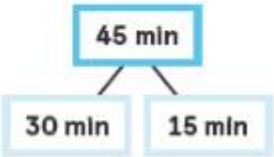

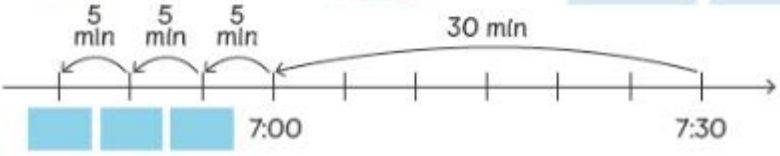

Lulu should leave at _____.

Guided Practice

Find the time each activity started.

1

(a)

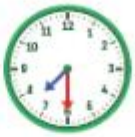

start → 35 minutes → end

(b)

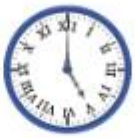

____ → 25 minutes →

(c)

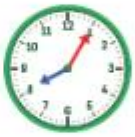

____ → 15 minutes →

(d)

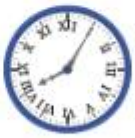

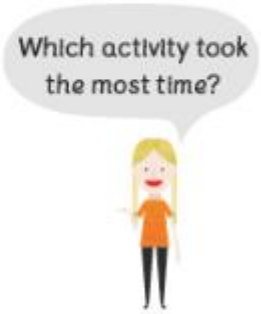

____ → 50 minutes →

2

(a) start ____ → 10 minutes → end 07:38

(b)

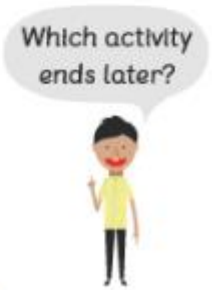

____ → 18 minutes → 12:09

Complete Worksheet **16** – Page **51**