Maths Lesson Thursday 26th March 2020

Telling the Time

Lesson 5

In Focus

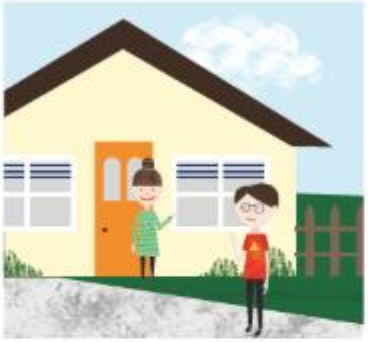

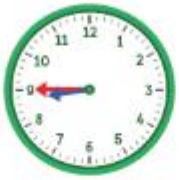

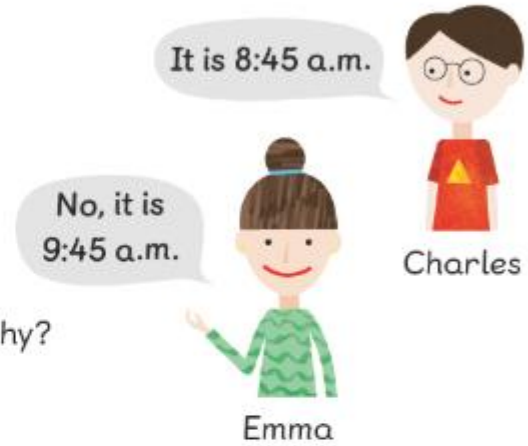

Who is correct? Why?

Let's Learn

1

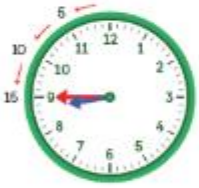

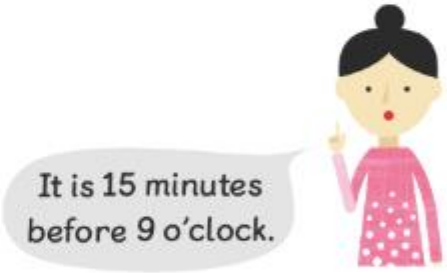

It is past 8 o'clock.
It is before 9 o'clock.

It is 15 minutes to 9 in the morning.
It is 8:45 a.m.

2 What time does each clock show?

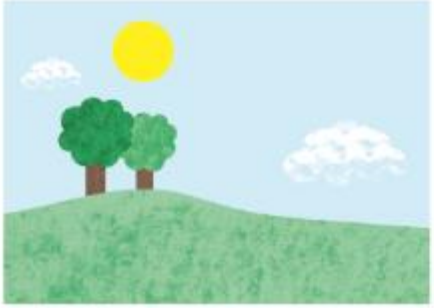

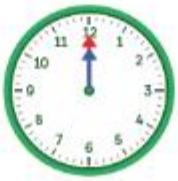

It is noon.

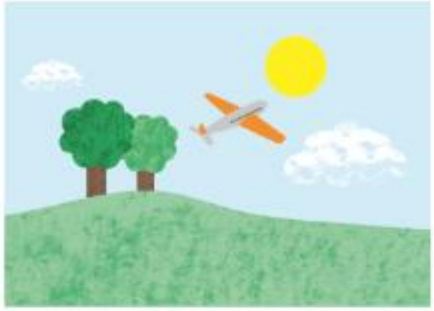

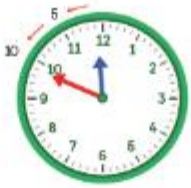

It leaves at 11 minutes to noon.

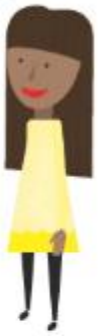

The plane leaves at 11:49 a.m.
The plane leaves at 11 minutes to 12 in the morning.

3

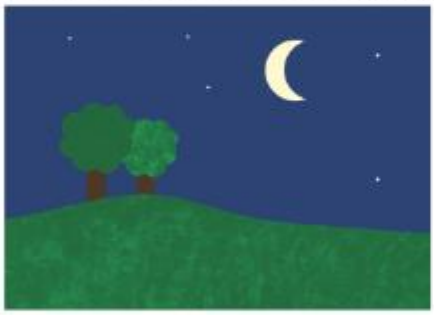

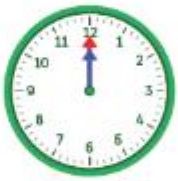

What time does each clock show?

It is midnight.

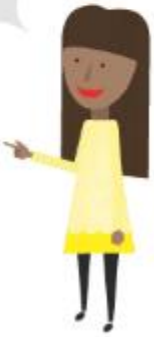

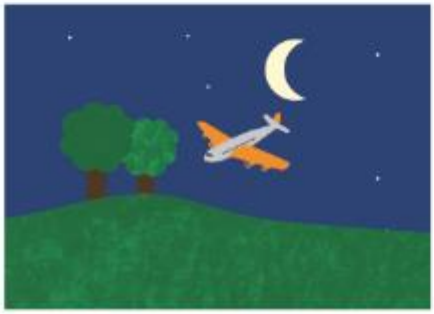

It arrives at 9 minutes to midnight.

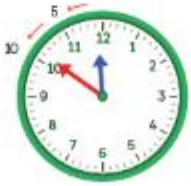

The flight arrives at 11:51 p.m.
The flight arrives at 9 minutes to 12 at night.

2 Tell the time. Write in a.m. or p.m.

(a)

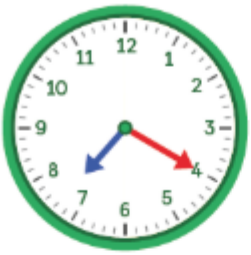

20 minutes past _____

in the morning

_____

(b)

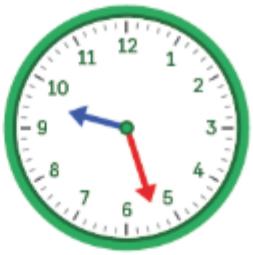

_____ minutes past 9

at night

_____

(c)

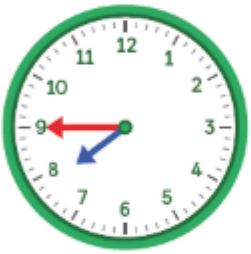

15 minutes to _____

in the morning

_____

(d)

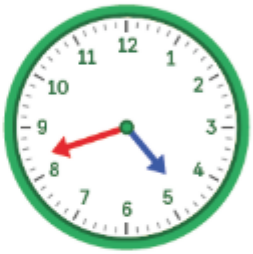

_____ minutes to 5

in the afternoon

_____

3 Where should the missing minute hand be pointing?

(a)

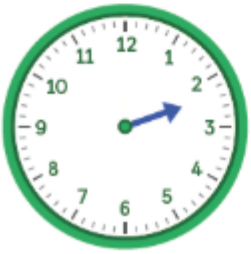

23 minutes past 2

(b)

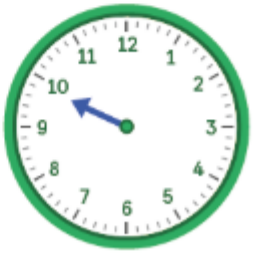

8 minutes to 10

Complete Worksheet **5** – Page **39 - 40**